Name ……

Year 1
Term 1 Test
Level 4

a) Finish the pattern:

●● ⊙⊙⊘⊘

b) 4 and 3 more = ☐

c) One more than 8 = ☐

d) One less than 6 = ☐

e) 7 + 3 = ☐

f) 8 – 4 = ☐

g)

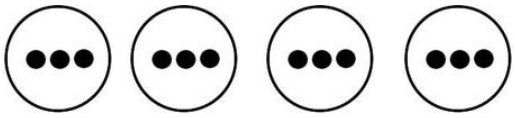

How many sets of 3? …….

h) Which shape is 8th in the line?

◆ ■ ▼ ● ◆ ■ ▼ ●

i) Draw 3 sets like this one: 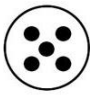

j) 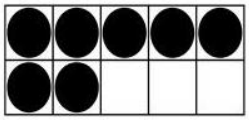

7 + ☐ = 10

Score /10